Types of Graphs

Bar Graph

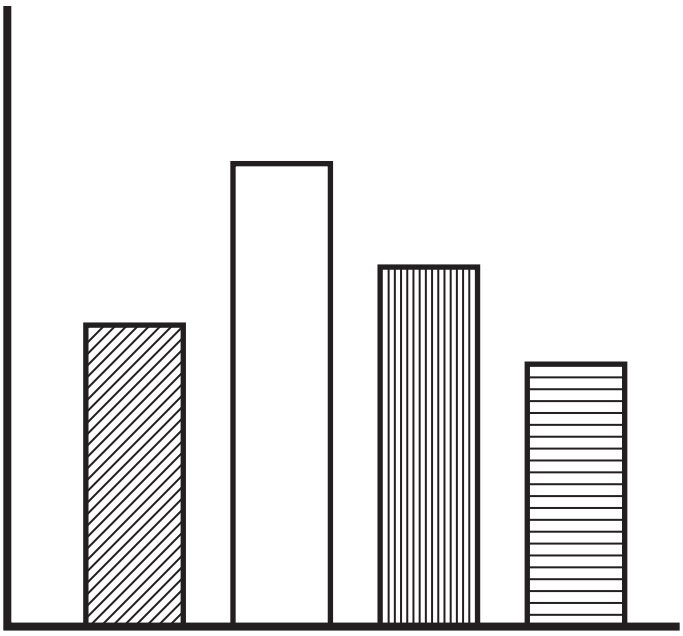

Tally Chart

yellow	𝍸	5
blue	𝍸 ||	7
red	|||	3
green	𝍸 𝍸	10

Pictograph

square	□
circle	○ ○
triangle	△ △ △ △
hexagon	⬡ ⬡ ⬡
star	☆ ☆ ☆ ☆ ☆

Pie Chart

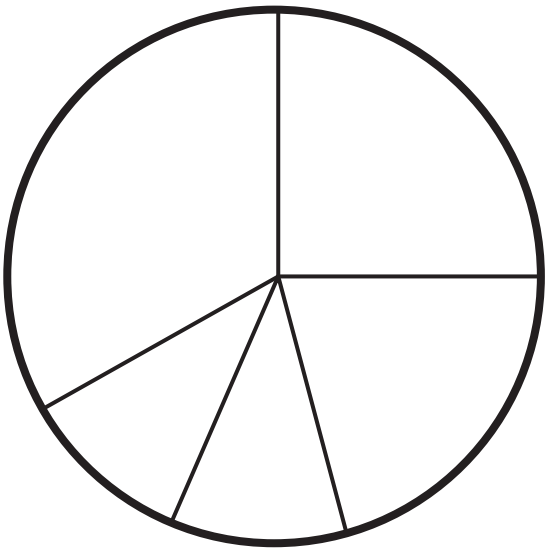

Bar Graph

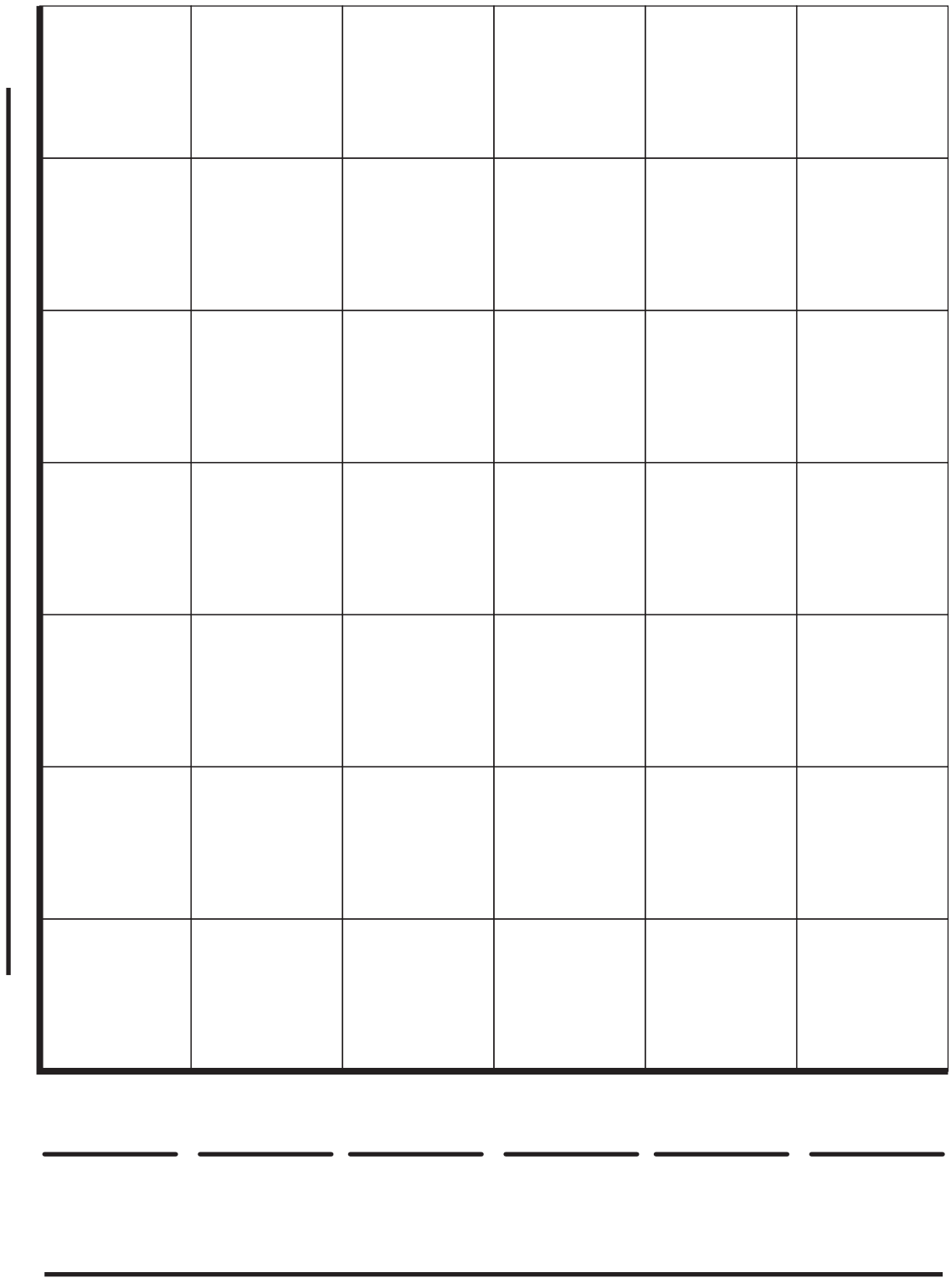

Title: _____

Tally Chart

Title:_____

_____	Tally Marks	Number

Pie Chart

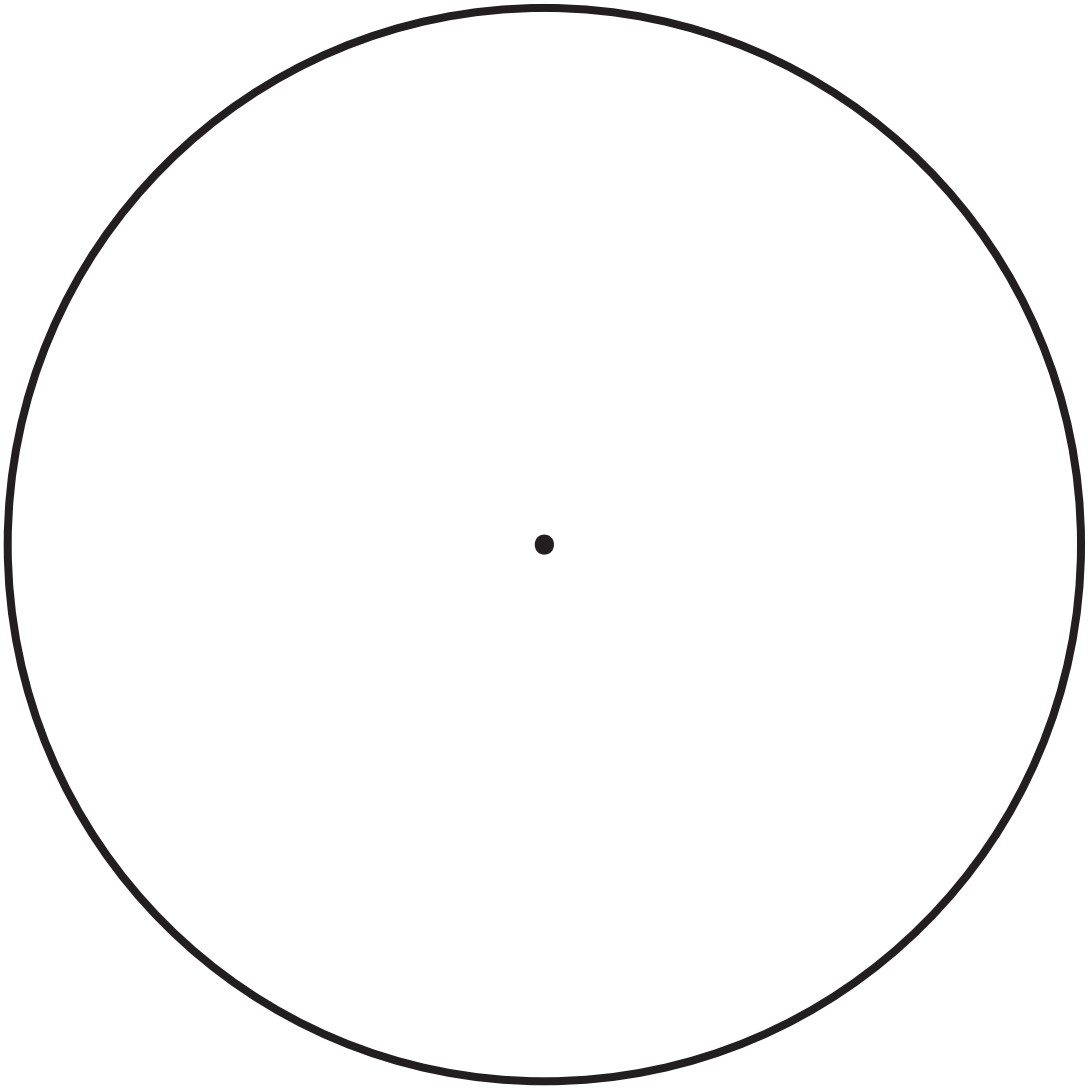

Title:_____

☐ _____ ☐ _____

☐ _____ ☐ _____

☐ _____ ☐ _____

Pictograph

Title:_____

_____

_____

_____

Name:_____ Date: _____

Pictograph

Use the pictograph below to answer the questions.
The graph shows the number of fish each child caught.

Jacob	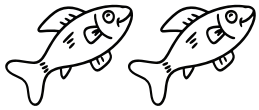
Liam	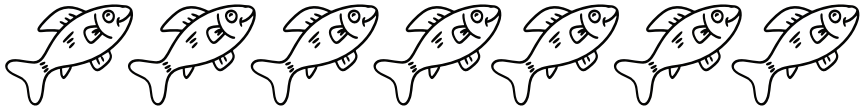
Peter	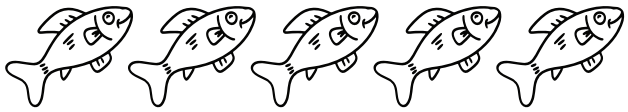
George	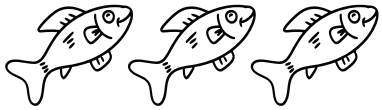

Who caught the most fish?

_____

How many fish did Jacob catch?

_____

How many more fish did Peter catch than George?

_____

What is the total number of fish caught by all the children?

_____

How many fewer fish did Liam catch than Peter?

_____

Name: _____ Date: _____

Bar Graph

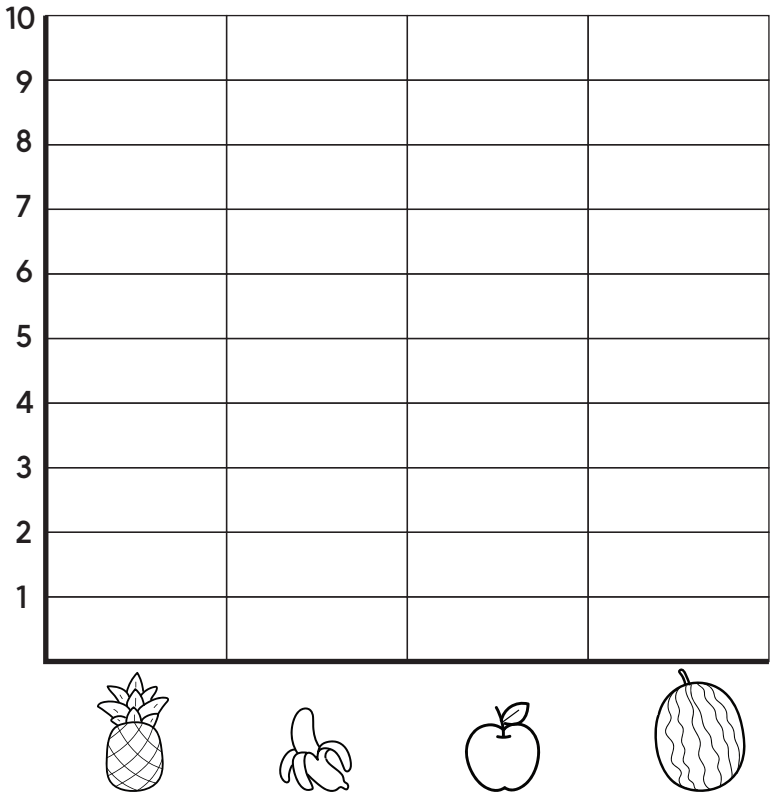

Complete the bar graph using the data provided below, then answer the following questions.

Fruits	Number of Students
	3
	7
	10
	5

Which fruit was chosen by the most students?

_____

How many students chose bananas?

_____

Which fruit was chosen by the least number of students?

_____

How many more students chose apples than watermelons?

_____

What is the total number of students who participated in the survey?

_____

Name: _____ Date: _____

Tally Chart

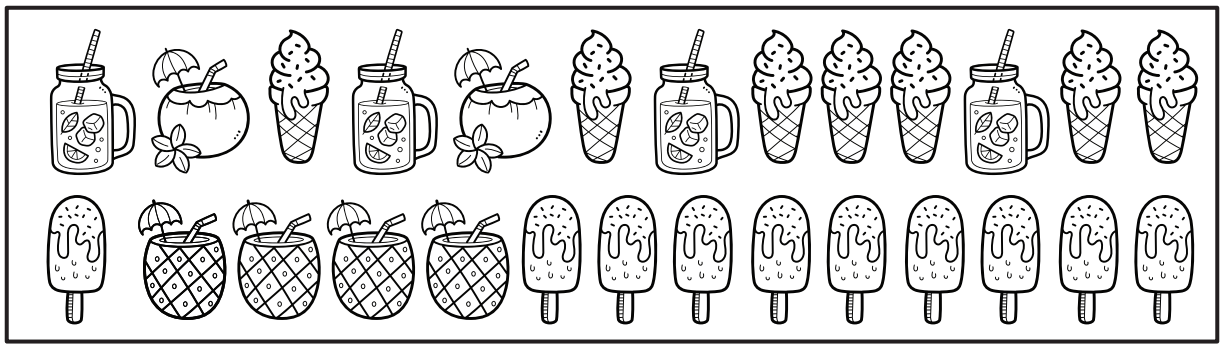

Use the given data to complete the tally chart, then answer the questions below.

Drinks	Tally	Total
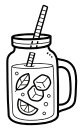		
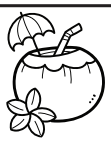		
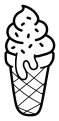		
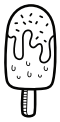		
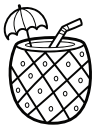		

How many ice creams are there?

_____

How many coconut juice and pineapple juice are there?

_____

How many fruit drinks are there?

_____

Name:_____ Date: _____

Pie Chart

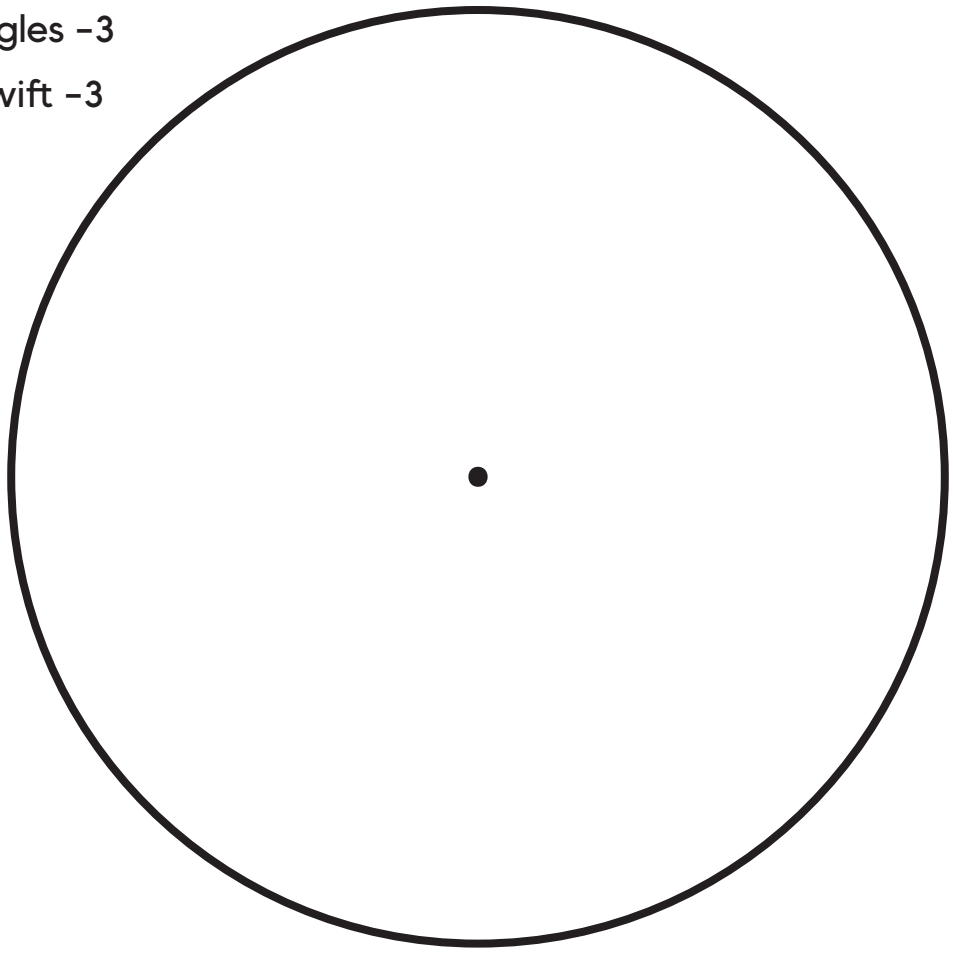

Anna asked her friends to vote for their favorite musical artist. Use the given data to complete the pie chart, then answer the questions below.

Ms. Rachel –10

Kidz Bop Kids –4

The Wiggles –3

Taylor Swift –3

Which musical artist received the most votes?

_____

How many more votes did Ms. Rachel get than The Wiggles?

_____

What is the total number of votes cast by Anna's friends?

_____