How many?

Valentine's Day

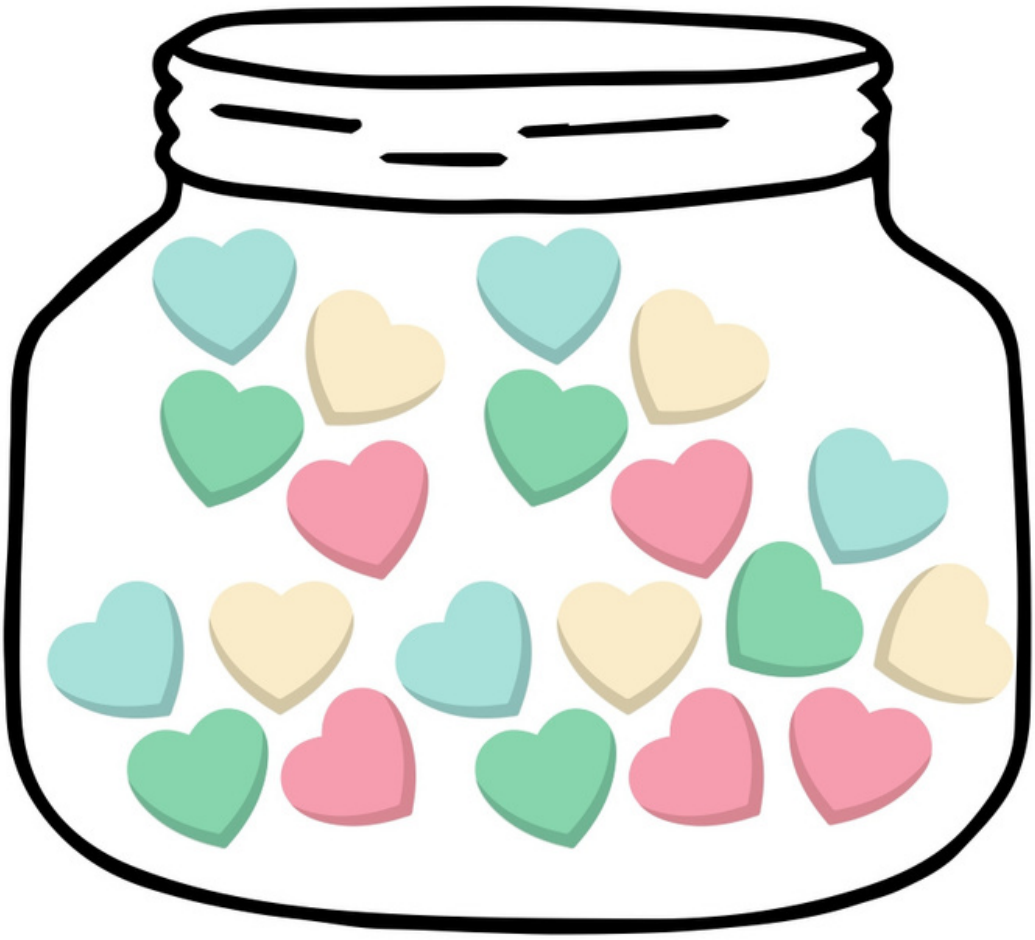

Count the hearts in the jar and write the answer below.

There are _____ hearts.

Count and Write

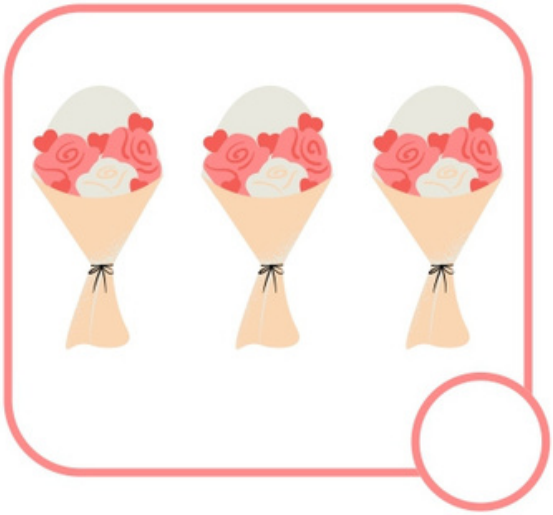

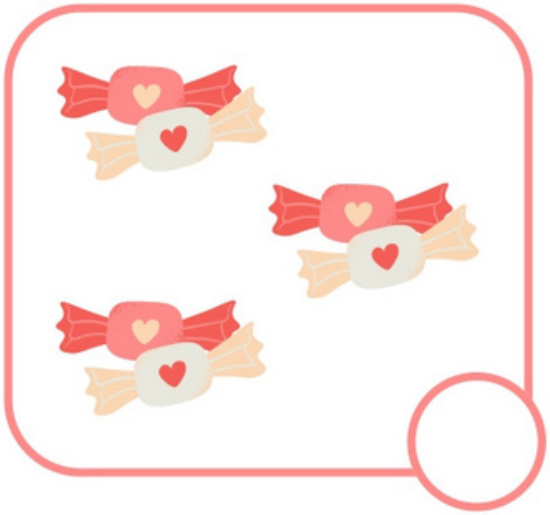

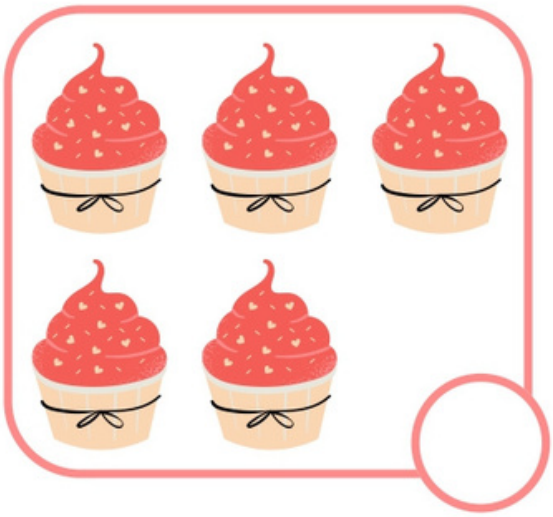

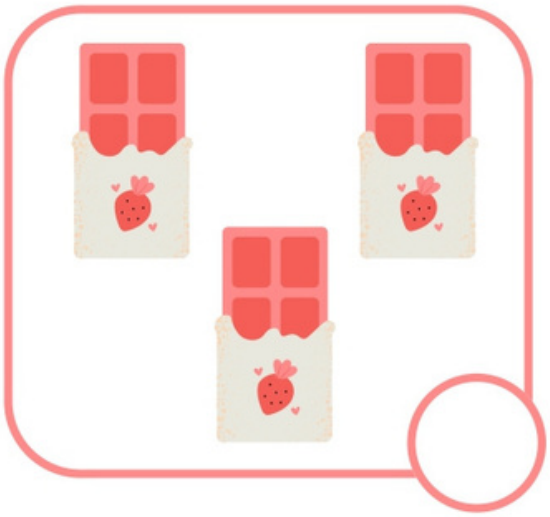

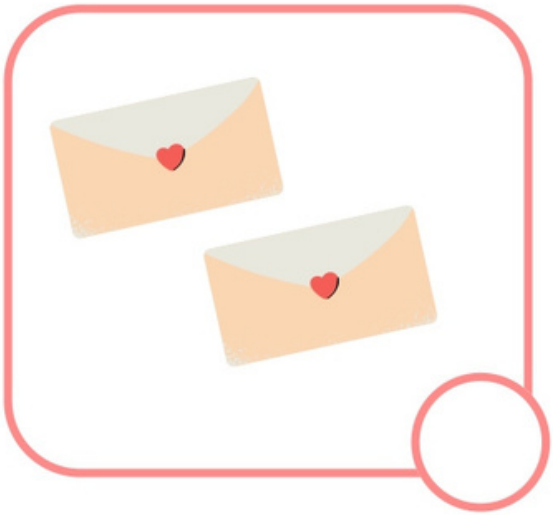

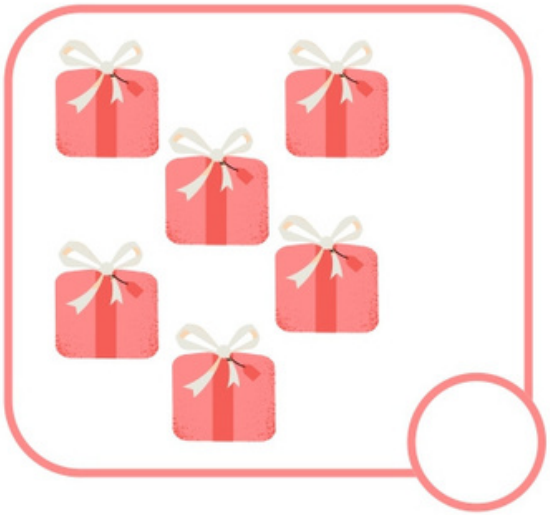

Count the Valentine's Day items and write the number in the circle.

Count and Write

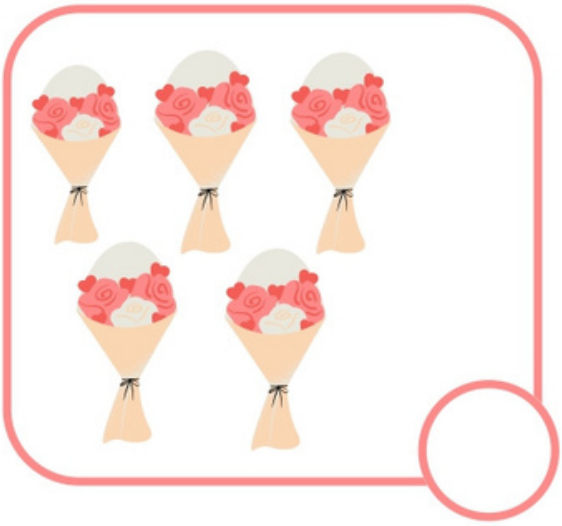

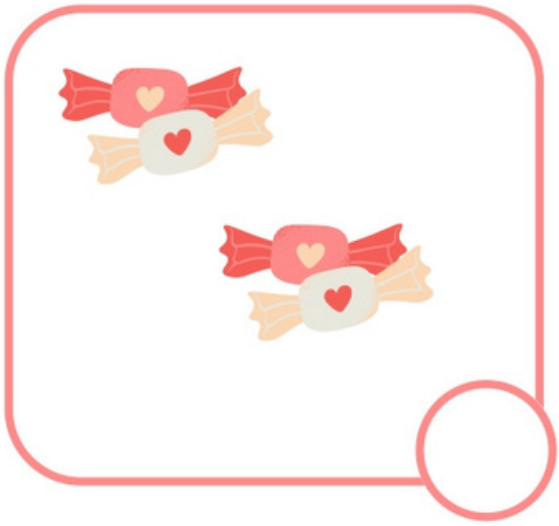

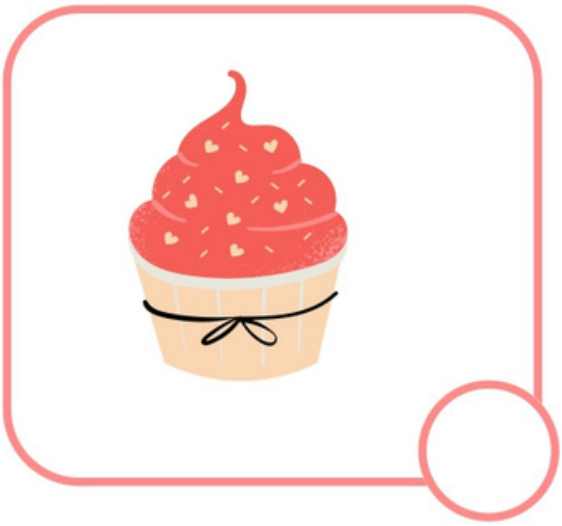

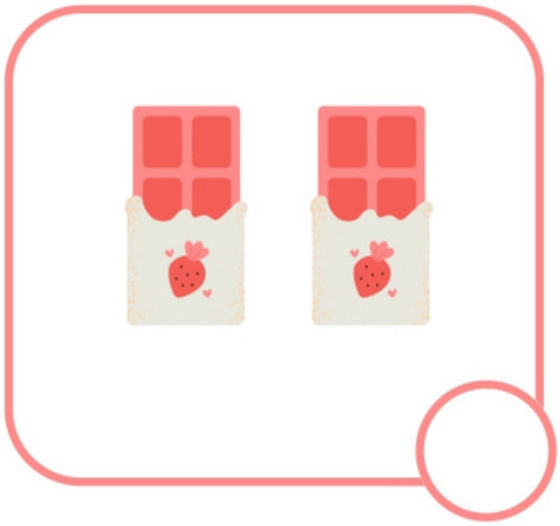

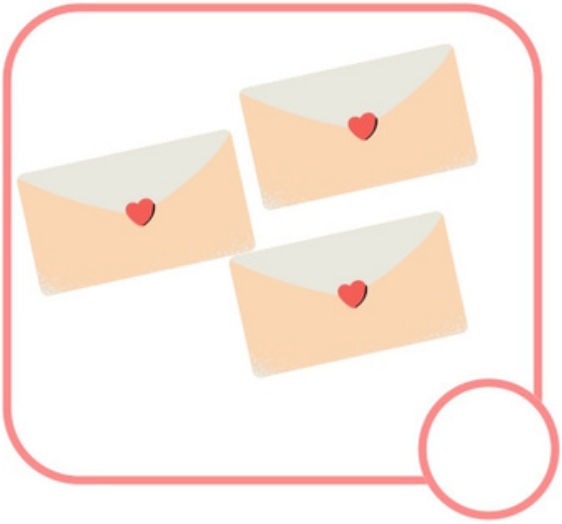

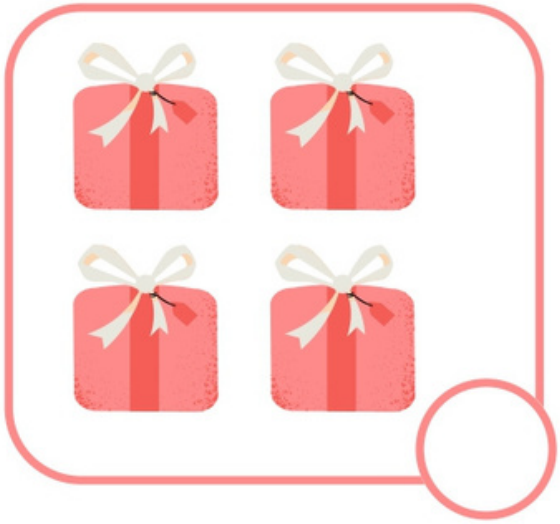

Count the Valentine's Day items and write the number in the circle.

Count and Write

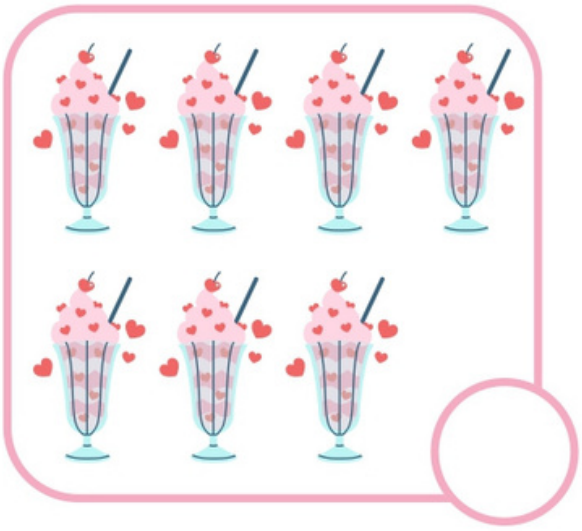

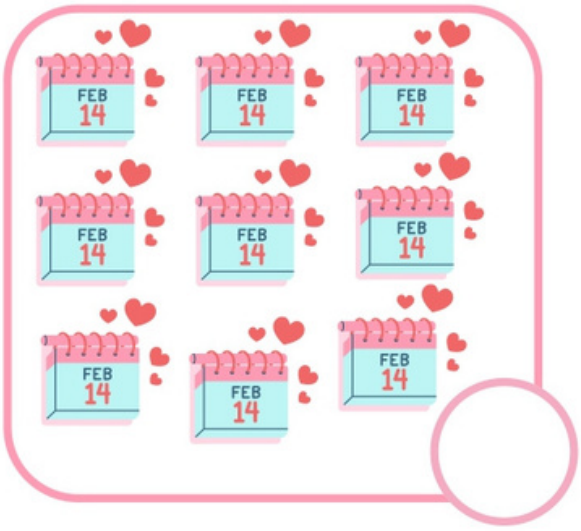

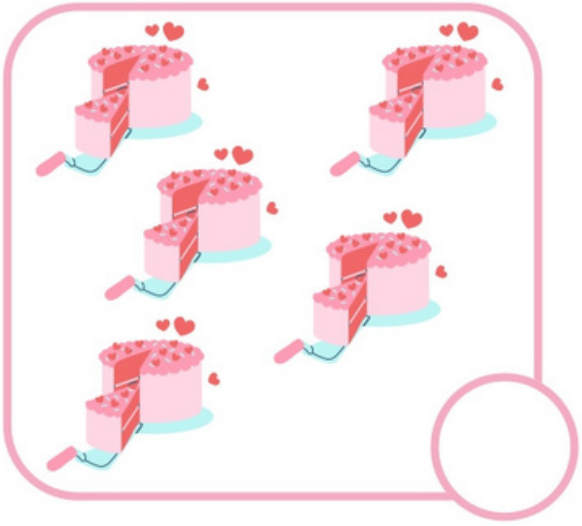

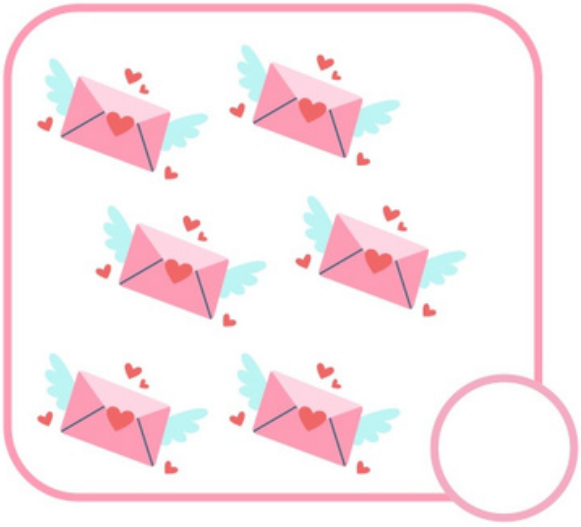

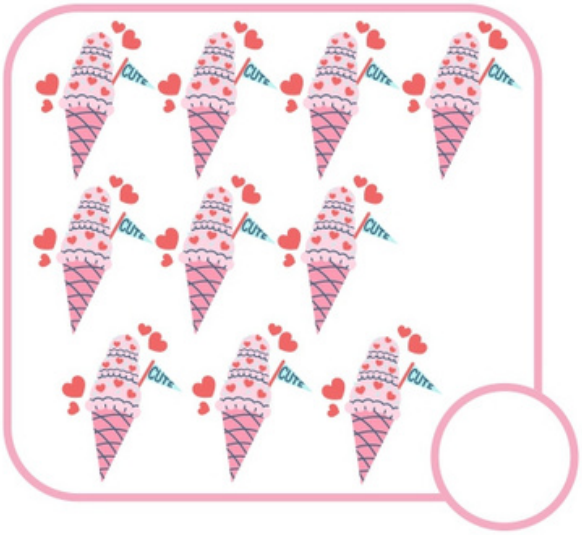

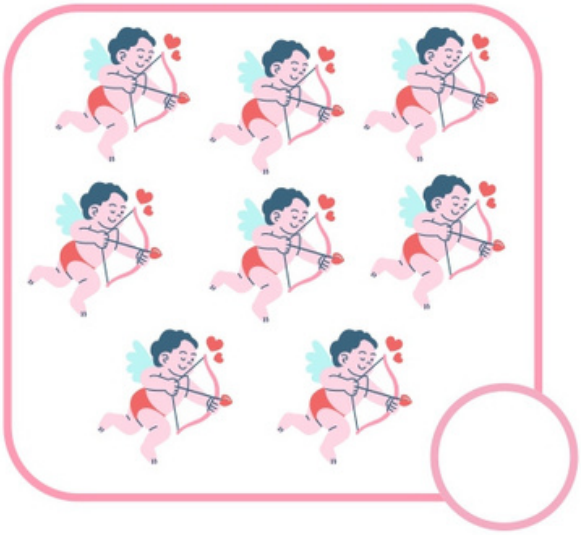

Count the Valentine's day objects and write the number in the circle.

Valentine's Day Counting

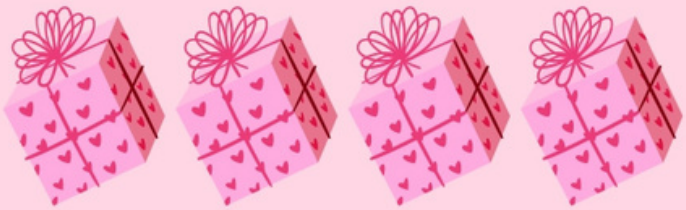

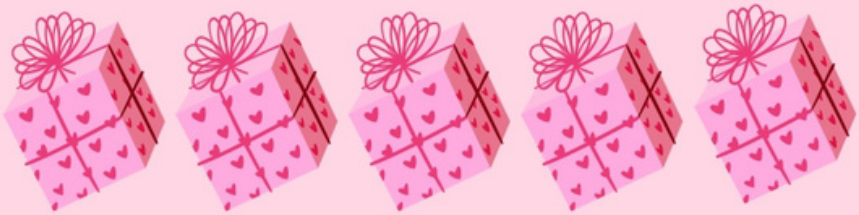

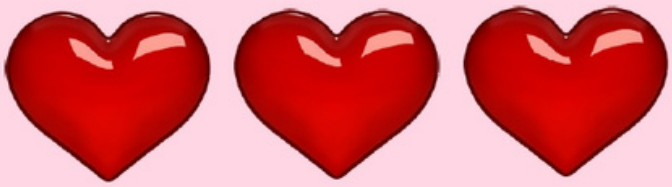

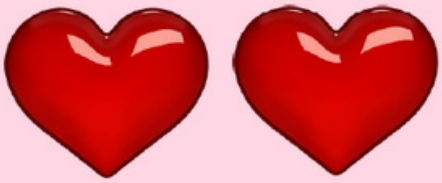

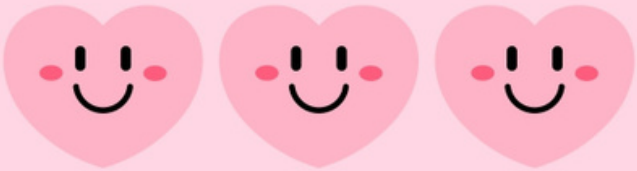

Count the Valentine's items and write the number in the box.

VALENTINE'S DAY

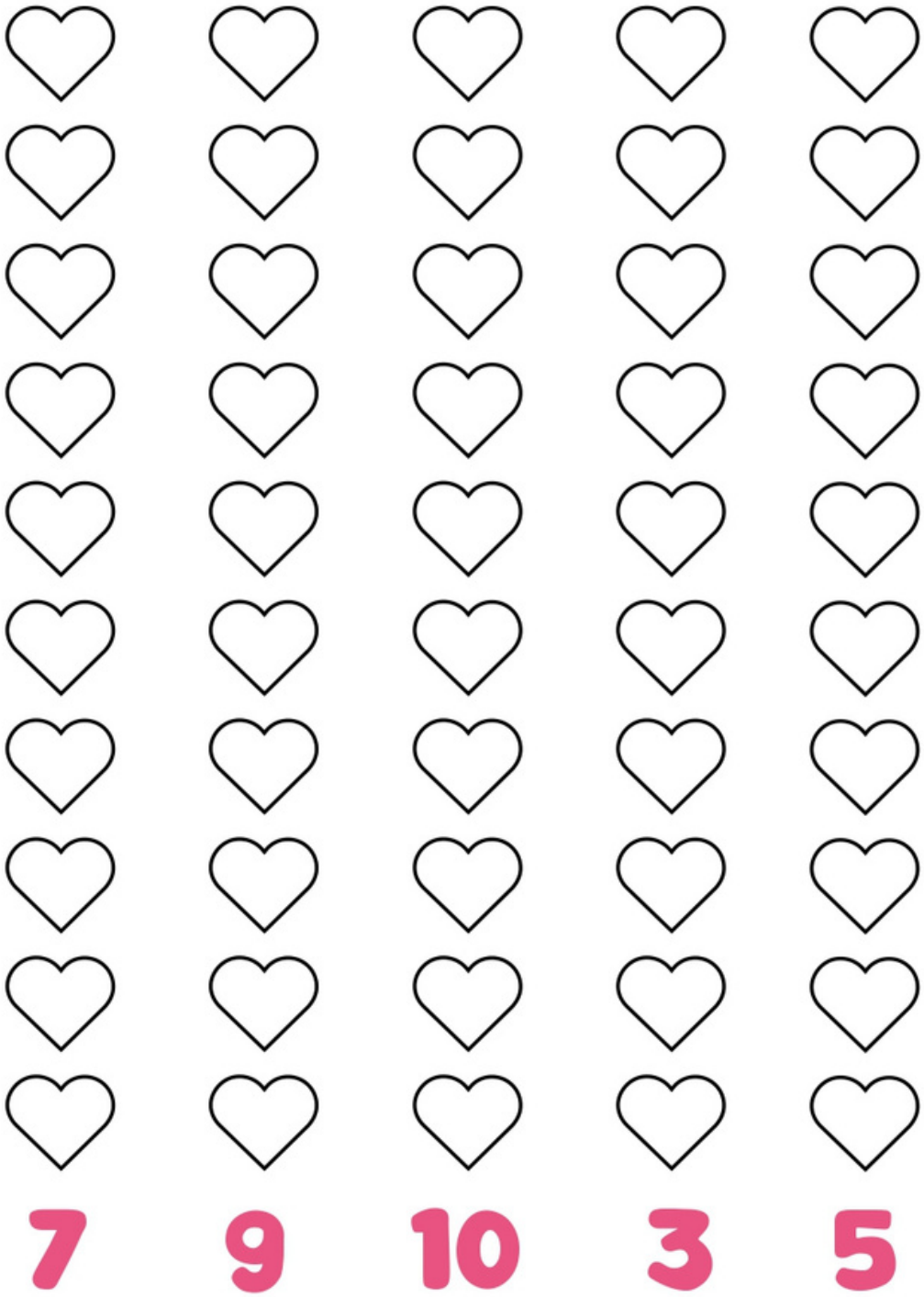

Heart Coloring

Color the connect number of the hearts.

VALENTINE'S DAY

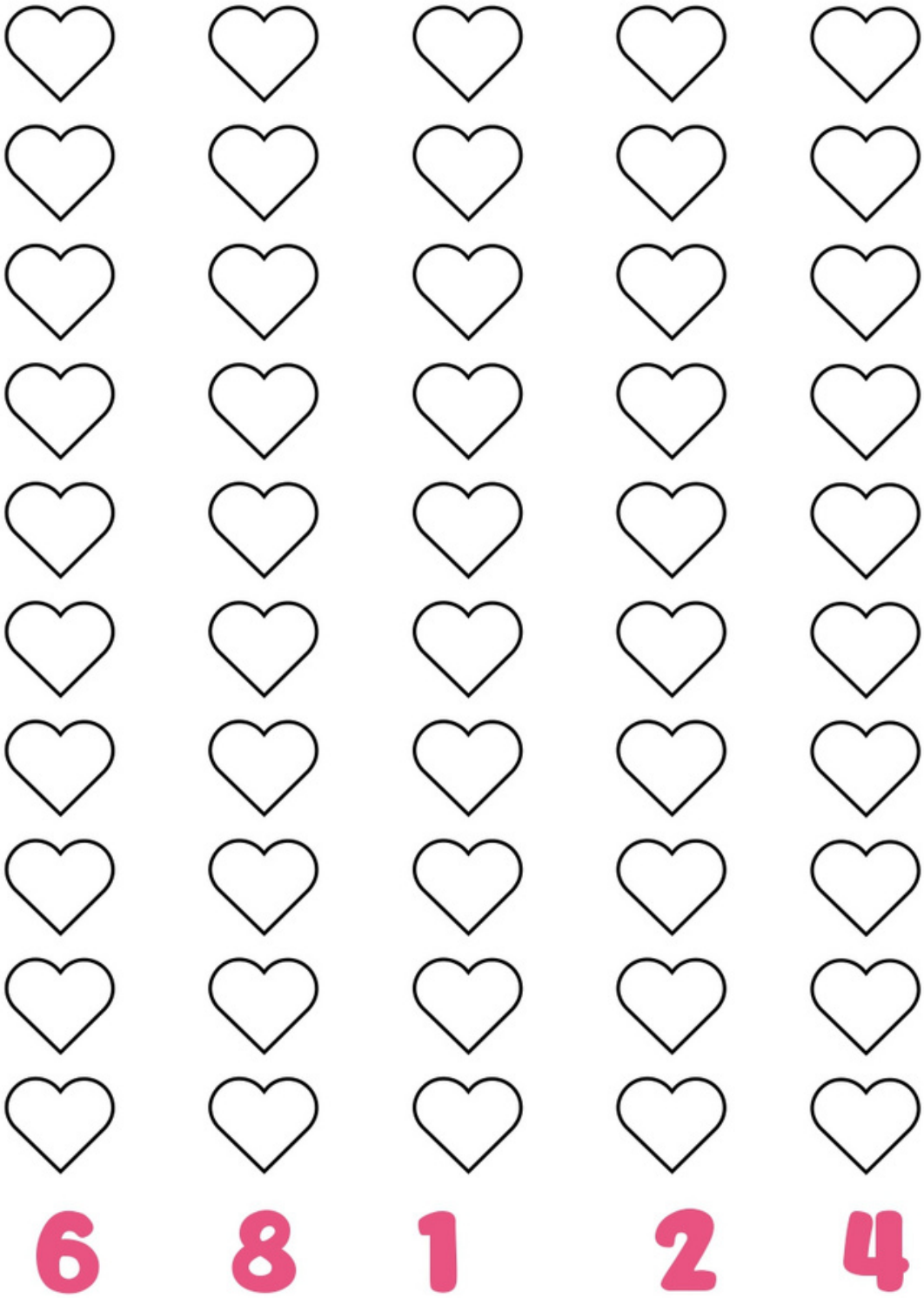

Heart Coloring

Color the connect number of the hearts.

Valentine's Day Addition

Count the Valentine's Day items and add the numbers.
Write the answers in the box.

12+ 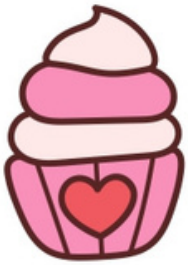	
13+ 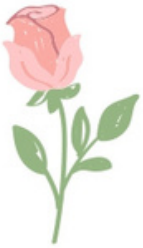	
10+ 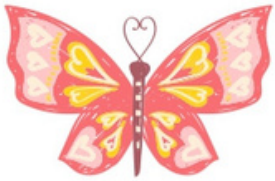	
15+ 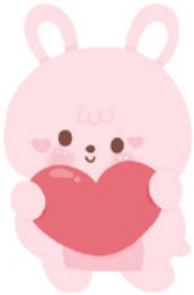	

Valentine's Day Subtraction

Count the Valentine's Day items and subtract numbers. Write the answers in the box.

14 - 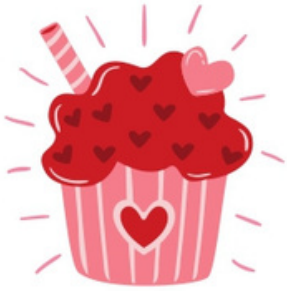

11 - 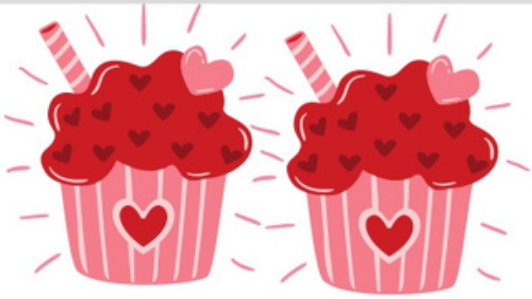

15 - 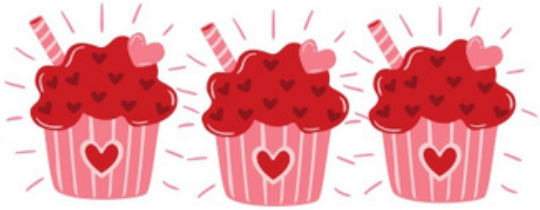

12 - 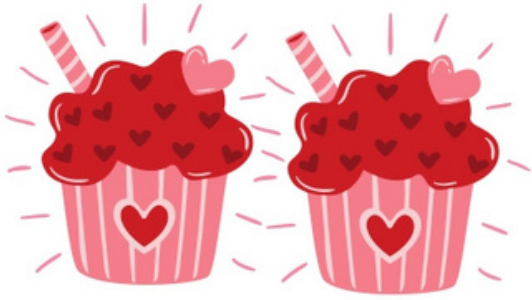

Valentine's Day Multiplication

Count the Valentine's Day items and multiply numbers. Write the answers in the box.

5 x 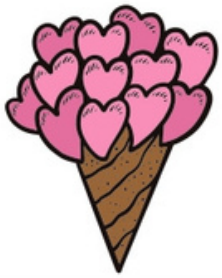	
3 x 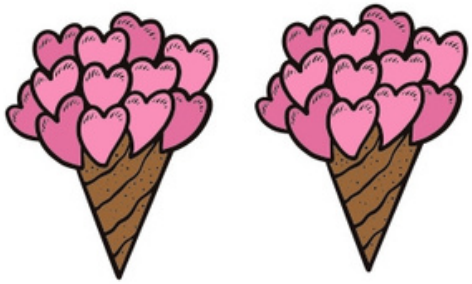	
2 x 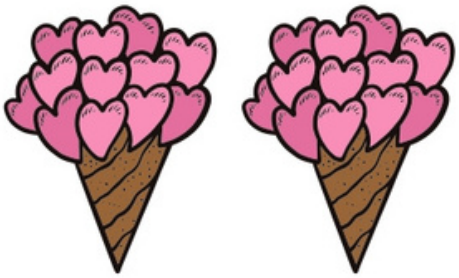	
4 x 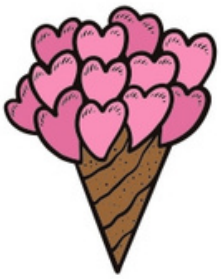	

Valentine's Day Division

Count the Valentine's Day items and divide numbers. Write the answers in the box.

20 ÷ 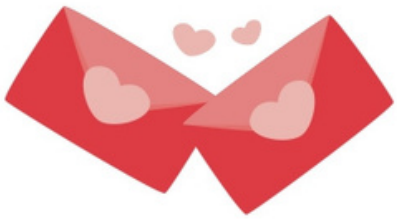	
10 ÷ 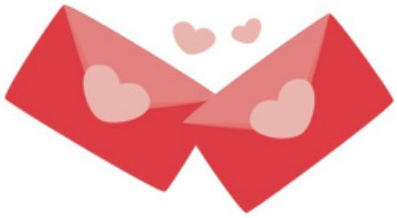	
30 ÷ 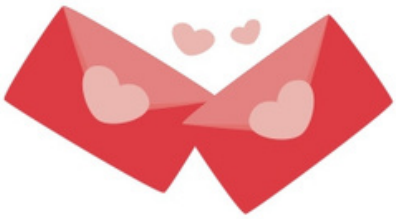	
60 ÷ 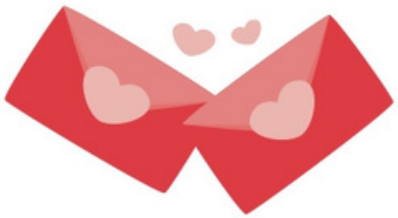	